THANK YOU FOR YOUR PURCHASE!

- Kim Maloney, MusicTeacherResources

Join the MTR FREE RESOURCE LIBRARY

Join the MTR MEMBERSHIP

SIGN UP and become a member of the ***MTR Email Club*** to gain exclusive access to **FREEBIES**!

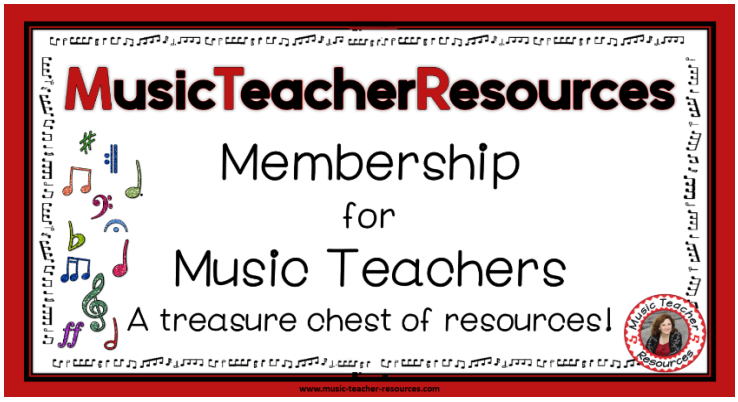

CHECKOUT the MTR Membership

TERMS OF USE / COPYRIGHT

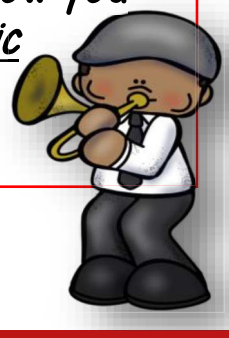

CLICK on Dizzy and he'll show you MORE ***music education*** resources!

By purchasing and/or downloading this electronic file, you agree to the terms of use stated below. For **personal** and **single-classroom use only**. If you are a traveling teacher and have more than one classroom, you may use it for each of your classrooms. No part of this file may be posted online, copied, or sold without the direct permission of the author. Violations are subject to penalties. If you would like to share this resource with friends, go back to Teachers Pay Teachers and purchase additional licenses.

CLIP ART & FONTS

STAY CONNECTED

©2023 www.music-teacher-resources.com All Rights Reserved

Do your students need more practice learning note values and reading rhythms?

Check out some of our best-selling products by CLICKING on the image below, or visit my store HERE.

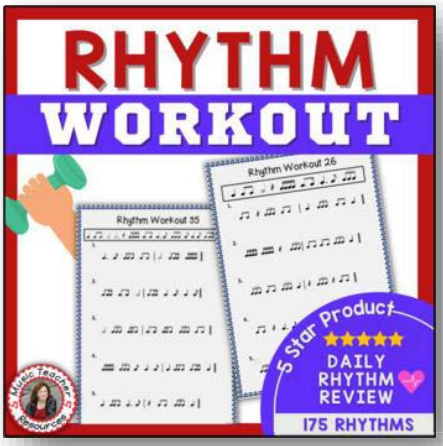

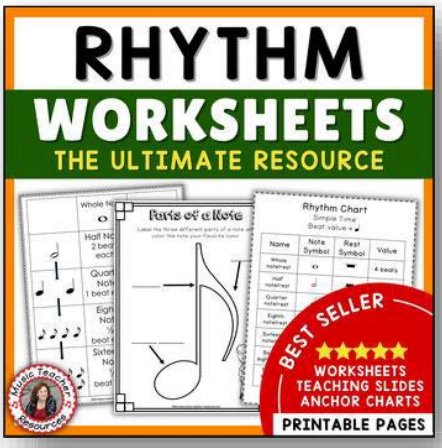

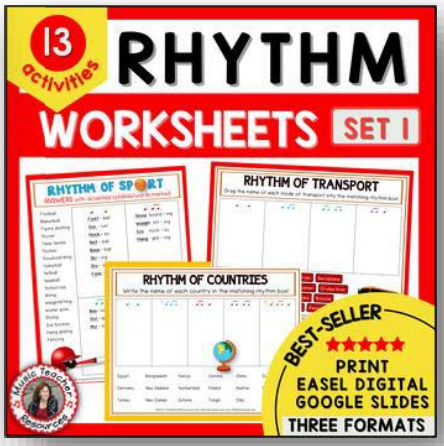

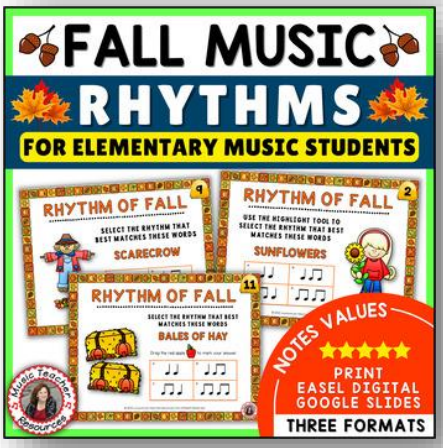

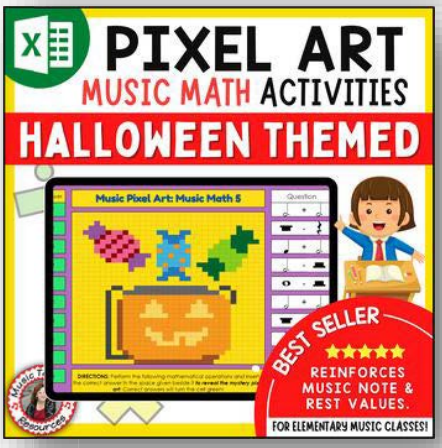

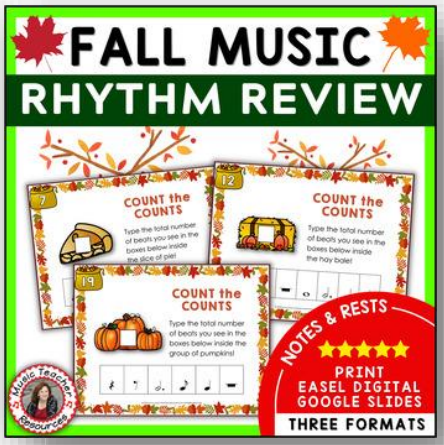

To preview and wish list more RHYTHM resources

Click Here

Kim Maloney www.music-teacher-resources.com

Note Value Review

Name: _____ Date: _____

1.

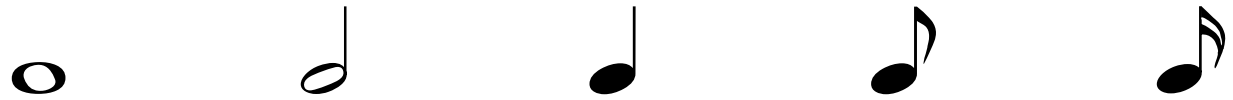

Circle the note that receives 1 count

2.

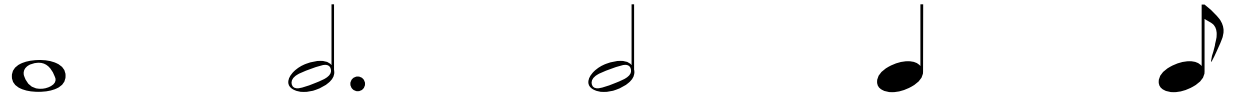

Circle the note that receives 4 counts

3.

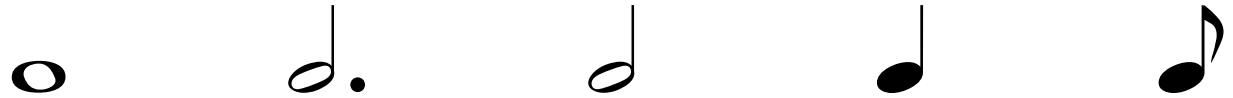

Circle the note that receives 2 counts

4.

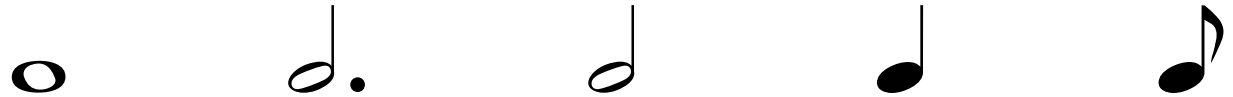

Circle the note that receives 3 counts

5.

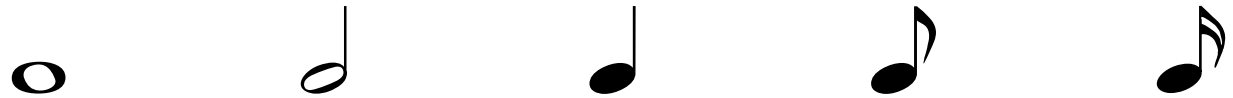

Circle the note that receives ½ of a count

6.

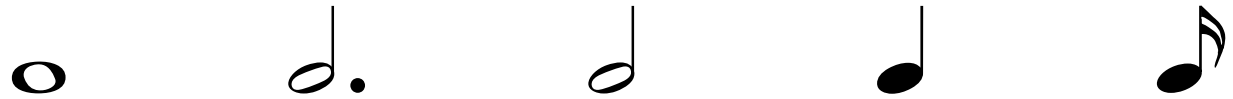

Circle the note that receives ¼ of a count

Note Value Review

ANSWERS

1.

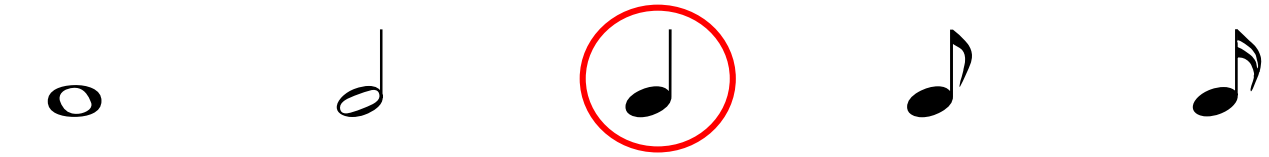

Circle the note that receives 1 count

2.

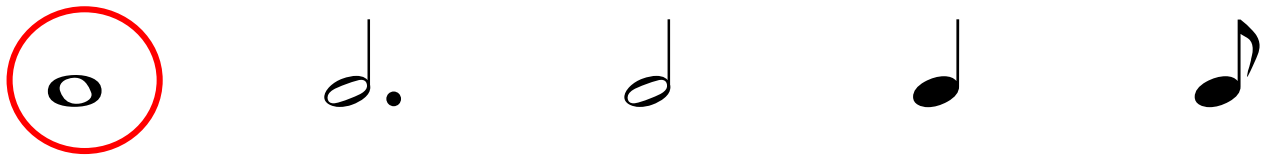

Circle the note that receives 4 counts

3.

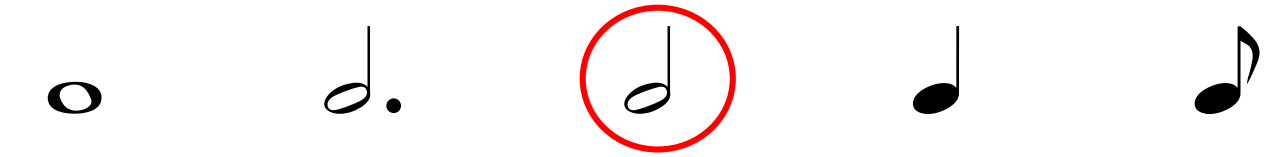

Circle the note that receives 2 counts

4.

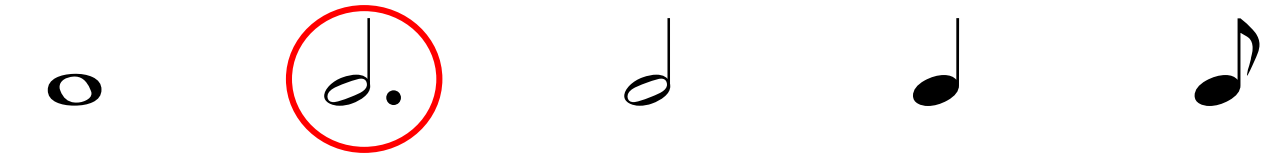

Circle the note that receives 3 counts

5.

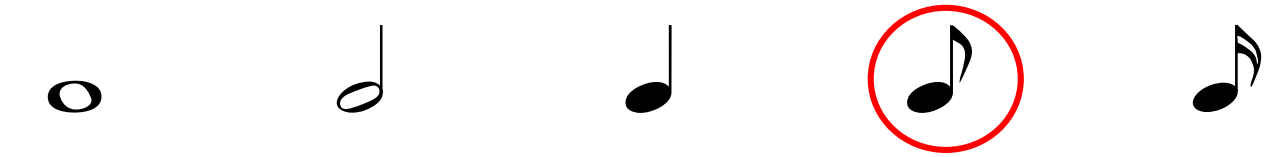

Circle the note that receives ½ of a count

6.

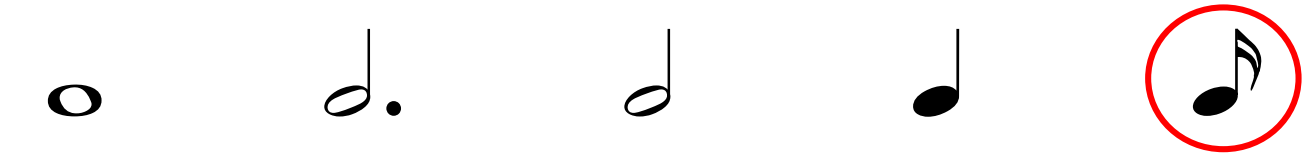

Circle the note that receives ¼ of a count

Note Value Review

Name: _____ Date: _____

1.

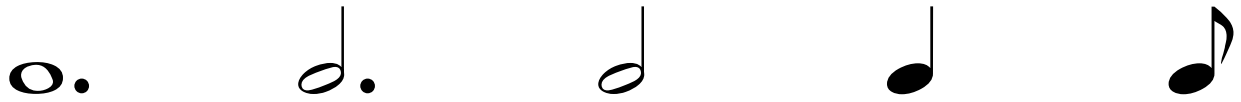

Circle the note that receives 3 counts

2.

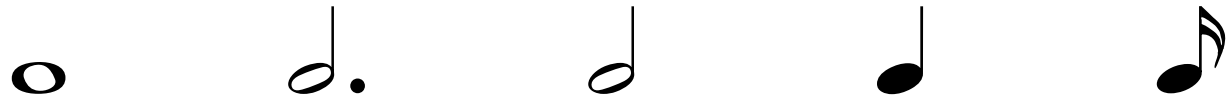

Circle the note that receives a ¼ of a count

3.

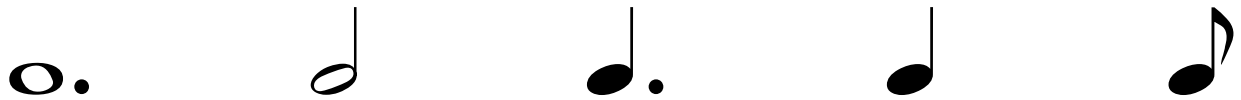

Circle the note that receives 6 counts

4.

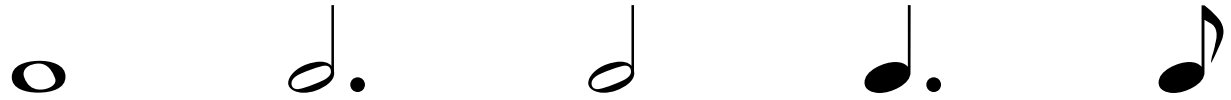

Circle the note that receives ½ of a counts

5.

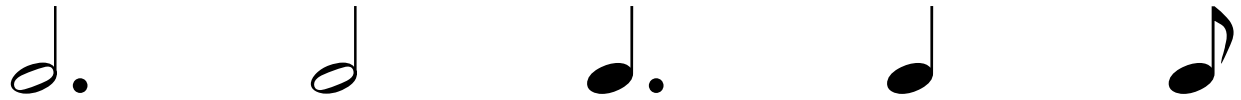

Circle the note that receives 1½ counts

6.

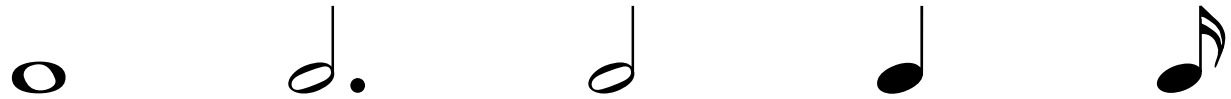

Circle the note that receives 4 counts

Note Value Review

ANSWERS

1.

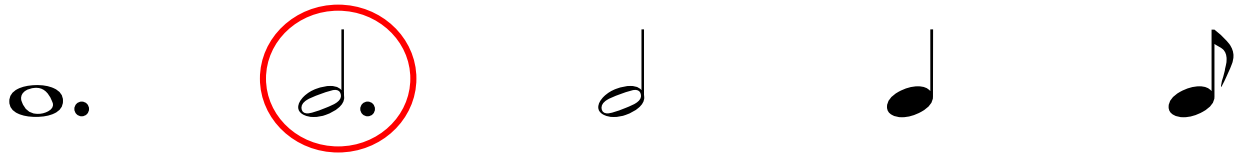

Circle the note that receives 3 counts

2.

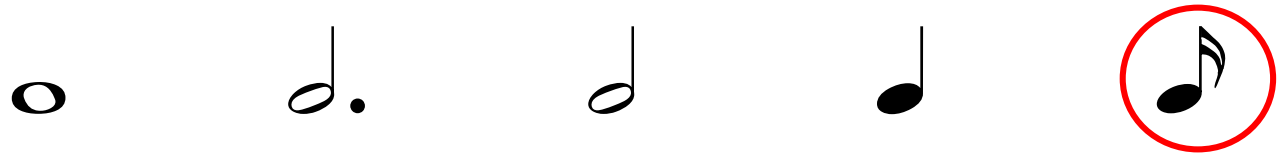

Circle the note that receives a ¼ of a count

3.

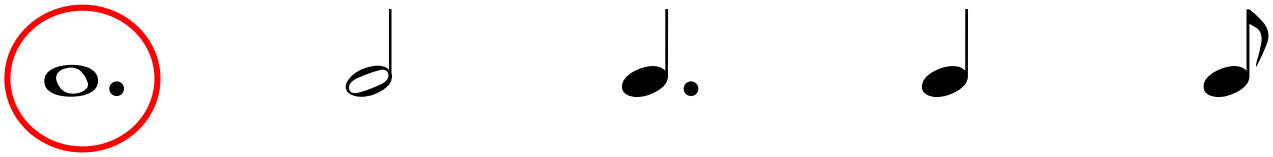

Circle the note that receives 6 counts

4.

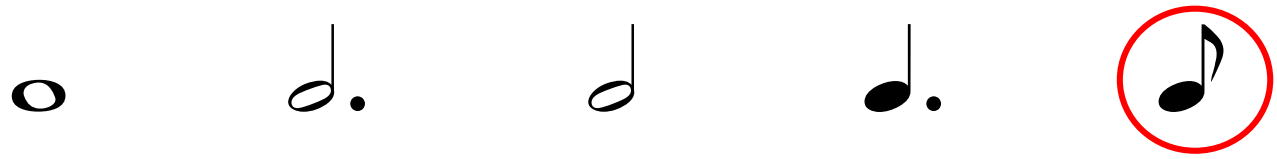

Circle the note that receives ½ of a counts

5.

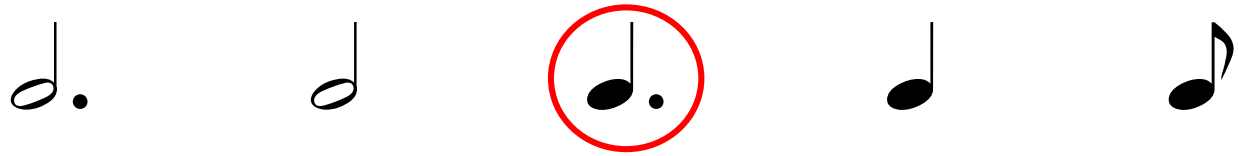

Circle the note that receives 1½ counts

6.

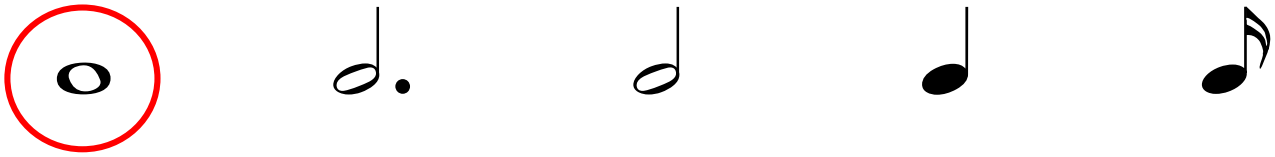

Circle the note that receives 4 counts